ST. THOMAS SCHOOL, LONI

SUBJECT: MATHEMATICS

CLASS – IV

❖ **Let's solve the puzzles given below:**

(a)

	+		=	8
+		+		
	-		=	6
=		=		
13		8		

(b)

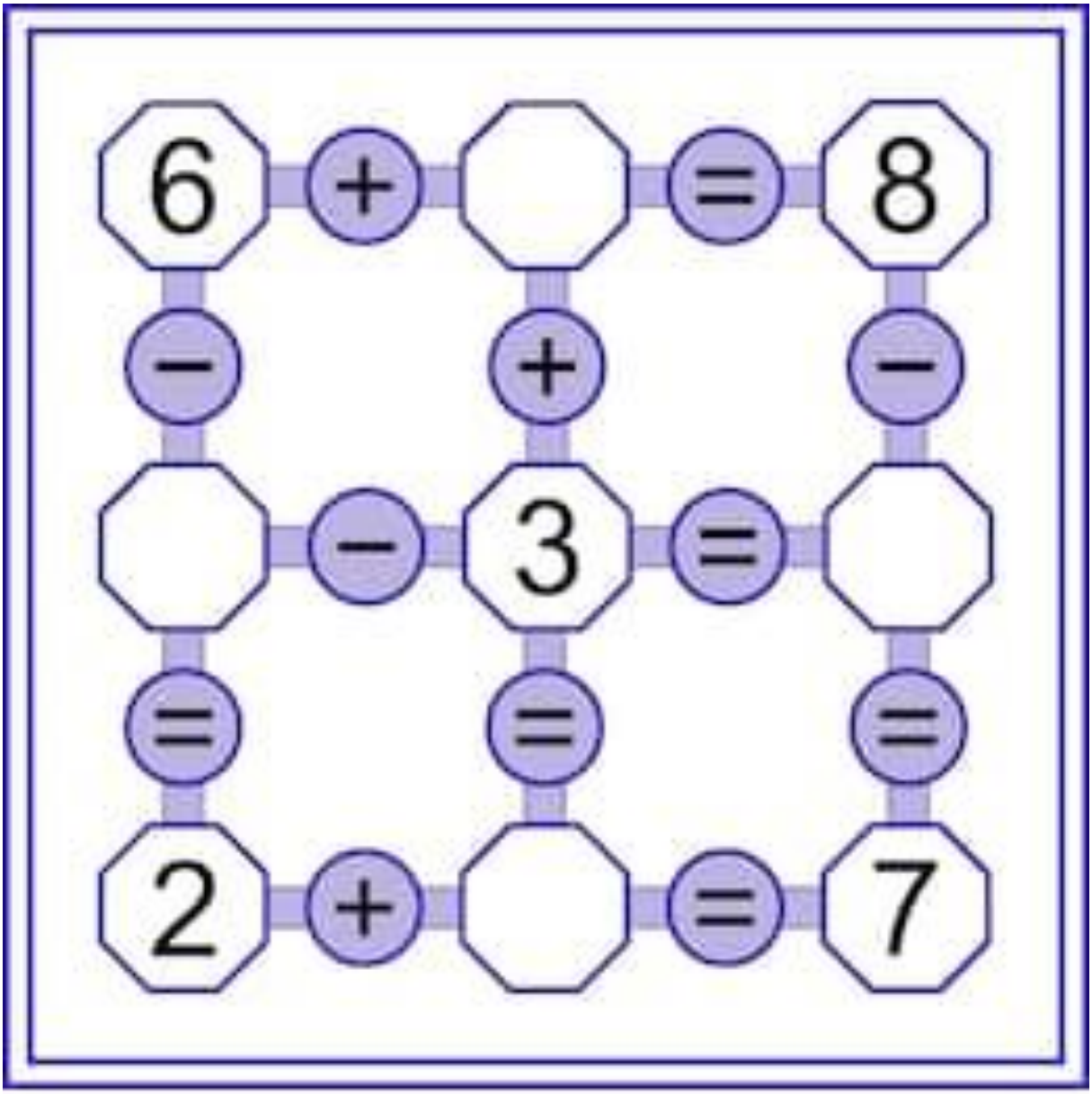

(c)

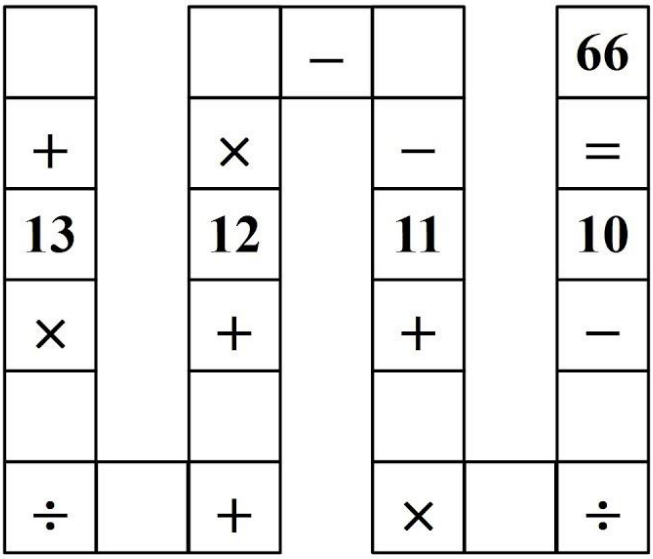

Place the numbers 1 to 9 to make a valid equation

- **Enjoy playing block puzzle game using the link given below:**
  https://play.google.com/store/apps/details?id=com.easybrain.block.puzzle.games
- **Boost up your calculation with math quiz game using the link given below:**

https://play.google.com/store/apps/details?id=com.rakibtech.mathquizgamecalculation